Roll it, Show it, Write it

draw it	Show in ten frame	write the number

© Little Learning Club

Roll them out, ADD them up!

roll out two dice, draw the numbers, then write out the answer

☐	+	☐	=	
☐	+	☐	=	
☐	+	☐	=	
☐	+	☐	=	
☐	+	☐	=	
☐	+	☐	=	

© Little Learning Club